O.P. JINDAL SCHOOL, SAVITRI NAGAR
Second Assessment (2023-2024)

Class: KG-I (A/B) **MM: 20**

Subject: Maths **Time: 1Hr. 30 minutes**

Name: _____ Roll No: _____ Date: 05/03/2024

Invigilator's Sign: _____ Marks obtained: _____ Examiner's Sign: _____

Q. I

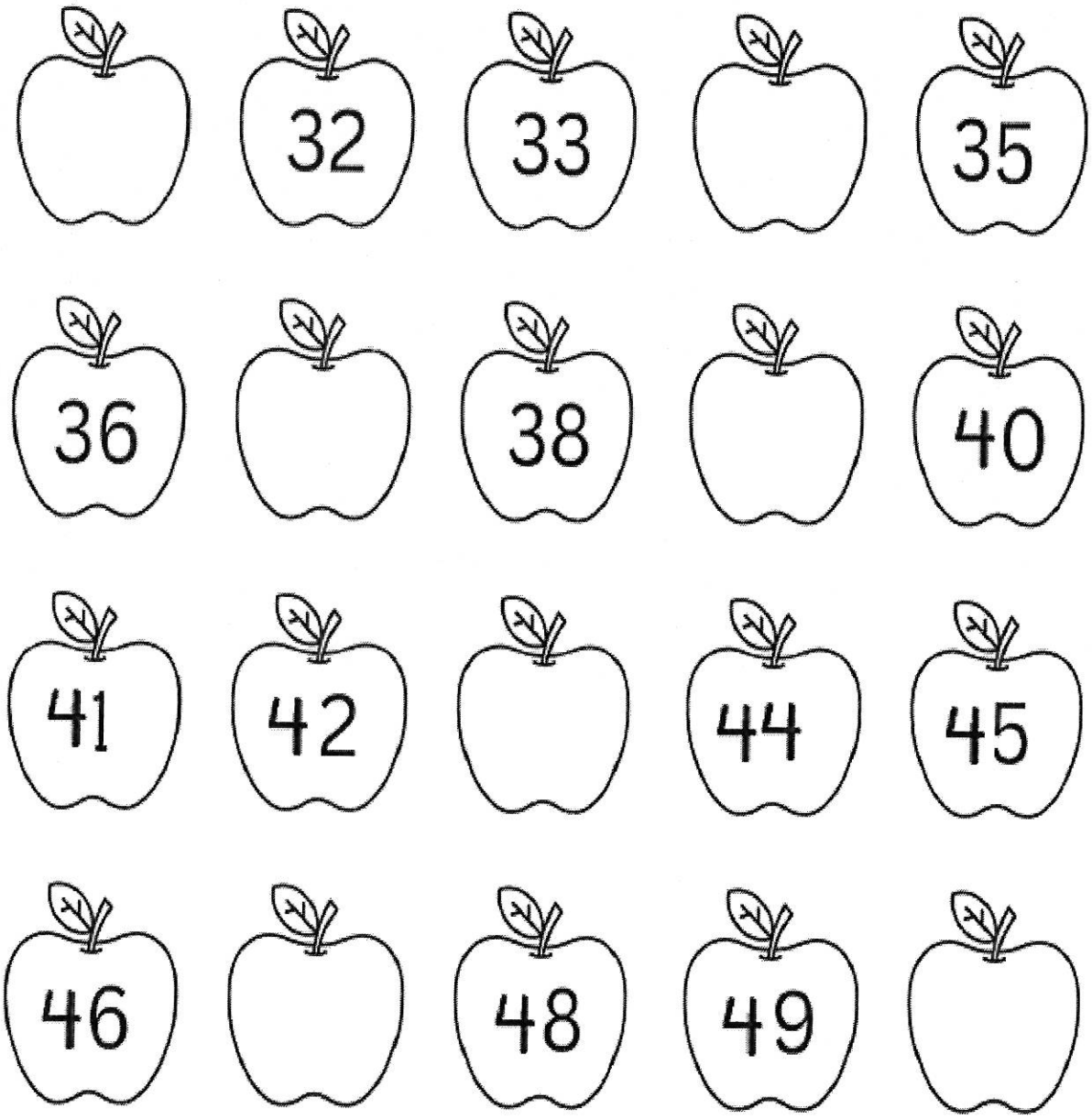

Fill in the missing numerals: **(1x 7 = 7 Marks)**

Q. II Count and circle the correct number: **(1/2x 6= 3 Marks)**

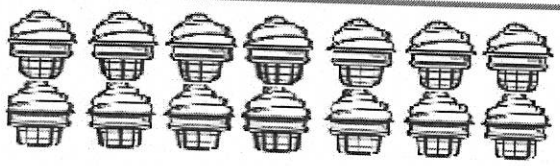 17 13 14	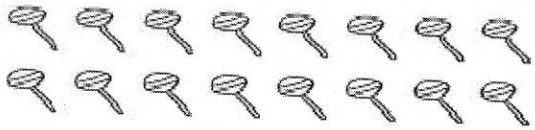 16 15 18
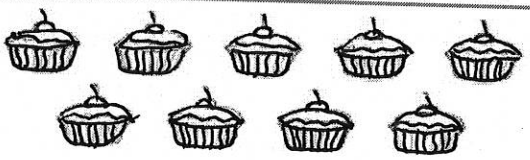 7 9 6	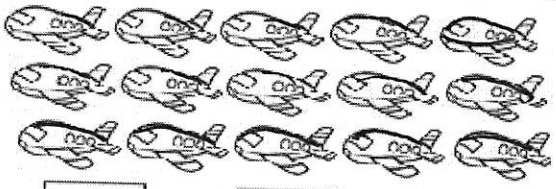 6 8 15
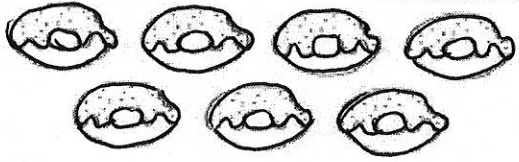 7 6 5	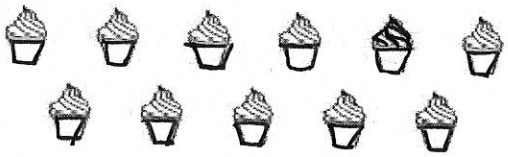 10 9 11

Q. III Count the objects and write the number: **(1/2x 4= 2 Marks)**

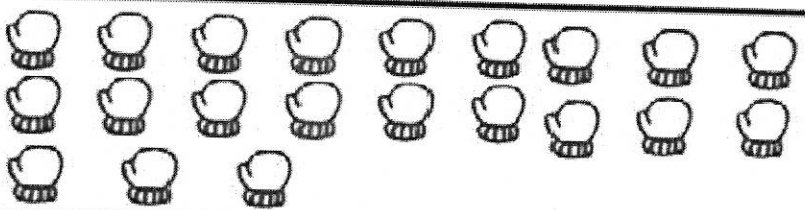	☐
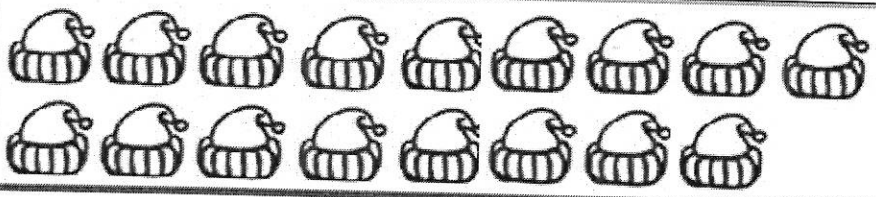	☐
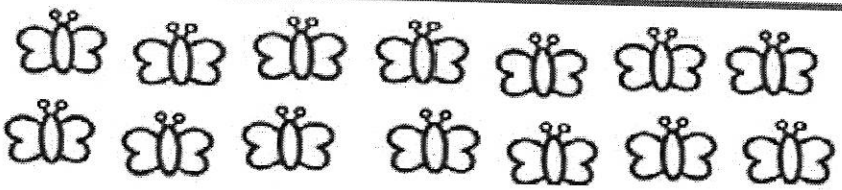	☐
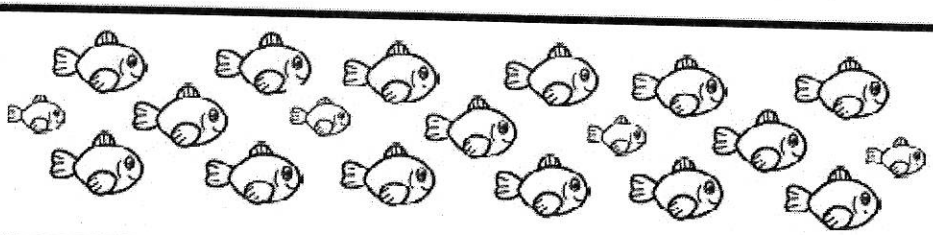	☐

Q. IV What Comes: **(1/2x 4= 2 Marks)**

Before:

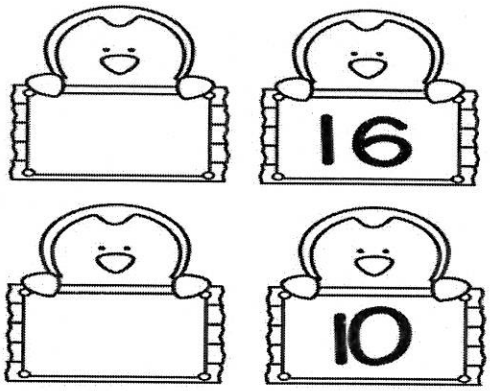

After:

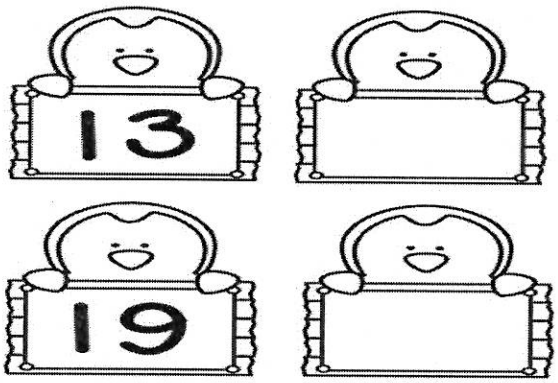

Q. V Write the number name of given numerals: **(1x 4= 4 Marks)**

5

1

3

2

Q. VI Count the objects and match with the correct number: (1/2x 4= 2 Marks)

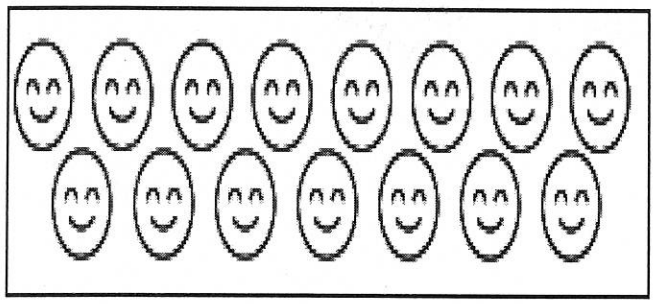

19

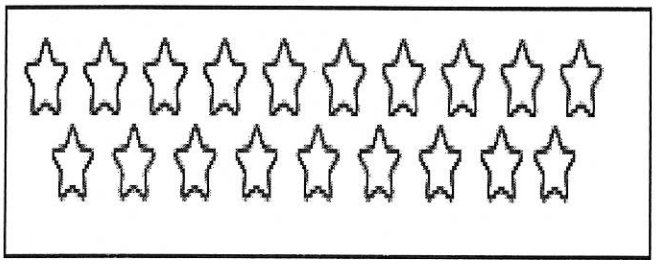

15

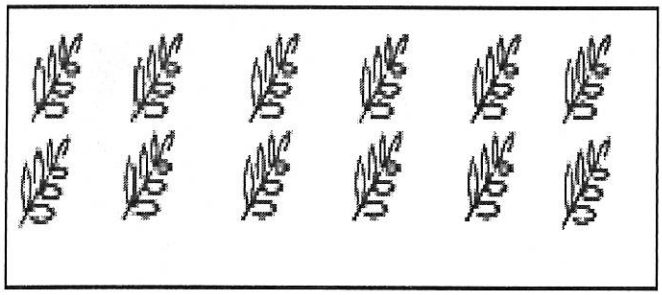

14

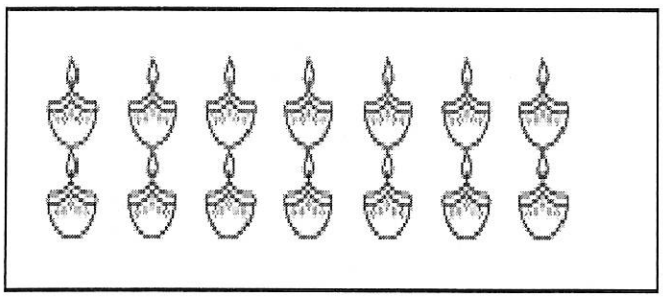

12

xxxx